WALT understand how to multiply two digits by two digits. Using an area model

1. Use mental methods to work out the answers below.

Complete the multiplications.

a) 6 × 6 = ☐

6 × 60 = ☐

b) 12 × 8 = ☐

12 × 80 = ☐

c) 32 × 3 = ☐

32 × 30 = ☐

d) 7 × 9 = ☐

7 × 90 = ☐

e) 21 × 4 = ☐

21 × 40 = ☐

f) 48 × 3 = ☐

48 × 30 = ☐

4. A machine prints 92 labels every minute. How many label will it print in 3/4 of an hour?

2.

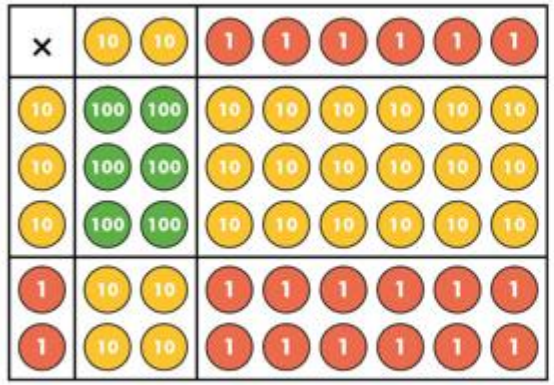

Use the place value counters to complete the multiplication grid and sentence.

×	20	6
30		
2		

26 × 32 = ☐

3. Use an area model to help you complete the multiplication.

a) 28 × 14 = ☐

×	20	8
10		
4		

b) 27 × 16 = ☐

×		

c) 35 × 22 = ☐

d) 45 × 36 = ☐