Let’s go on Safari!

Today we will be...

Using compass points to navigate around a map.

Next

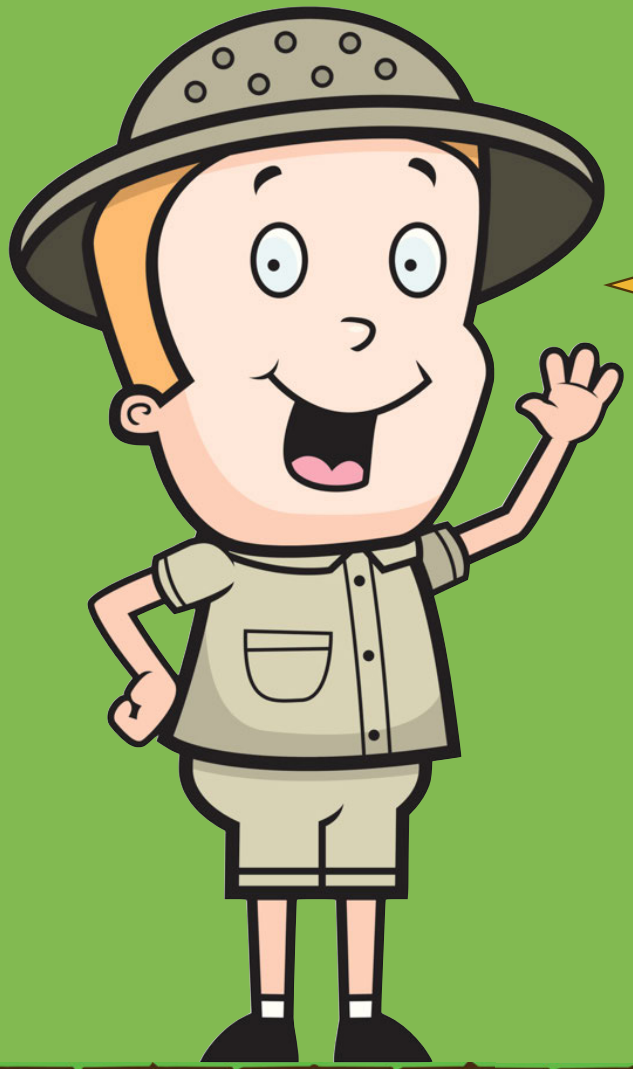

How many Kenyan animals can you remember?

Back

Next

www.planbee.com

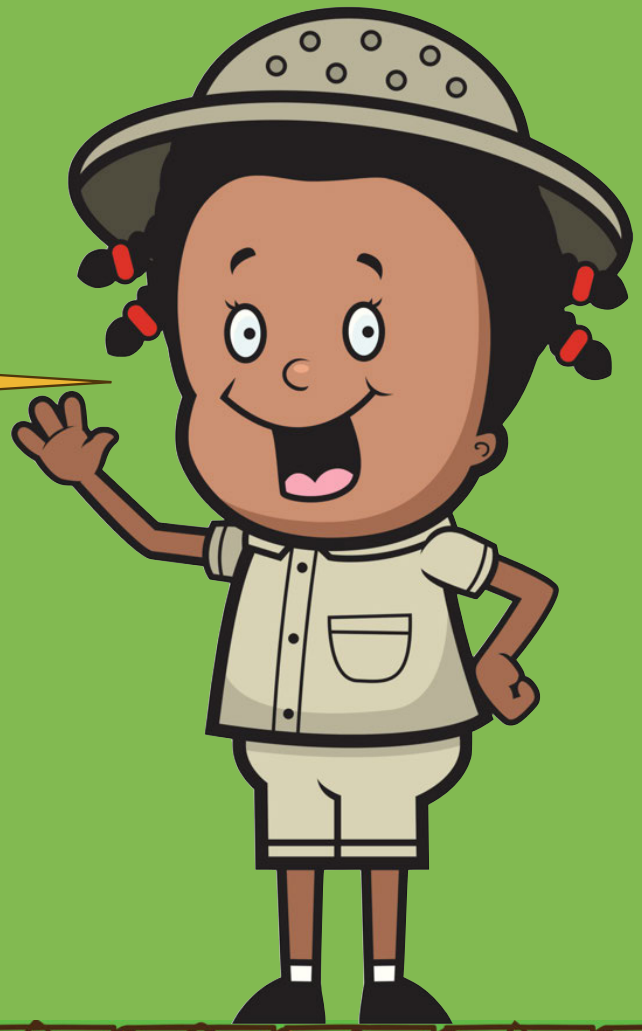

The map on the next slide shows some of the things we saw on our safari adventure. **Have a look at the map. What can you see?**

Back

Next

www.planbee.com

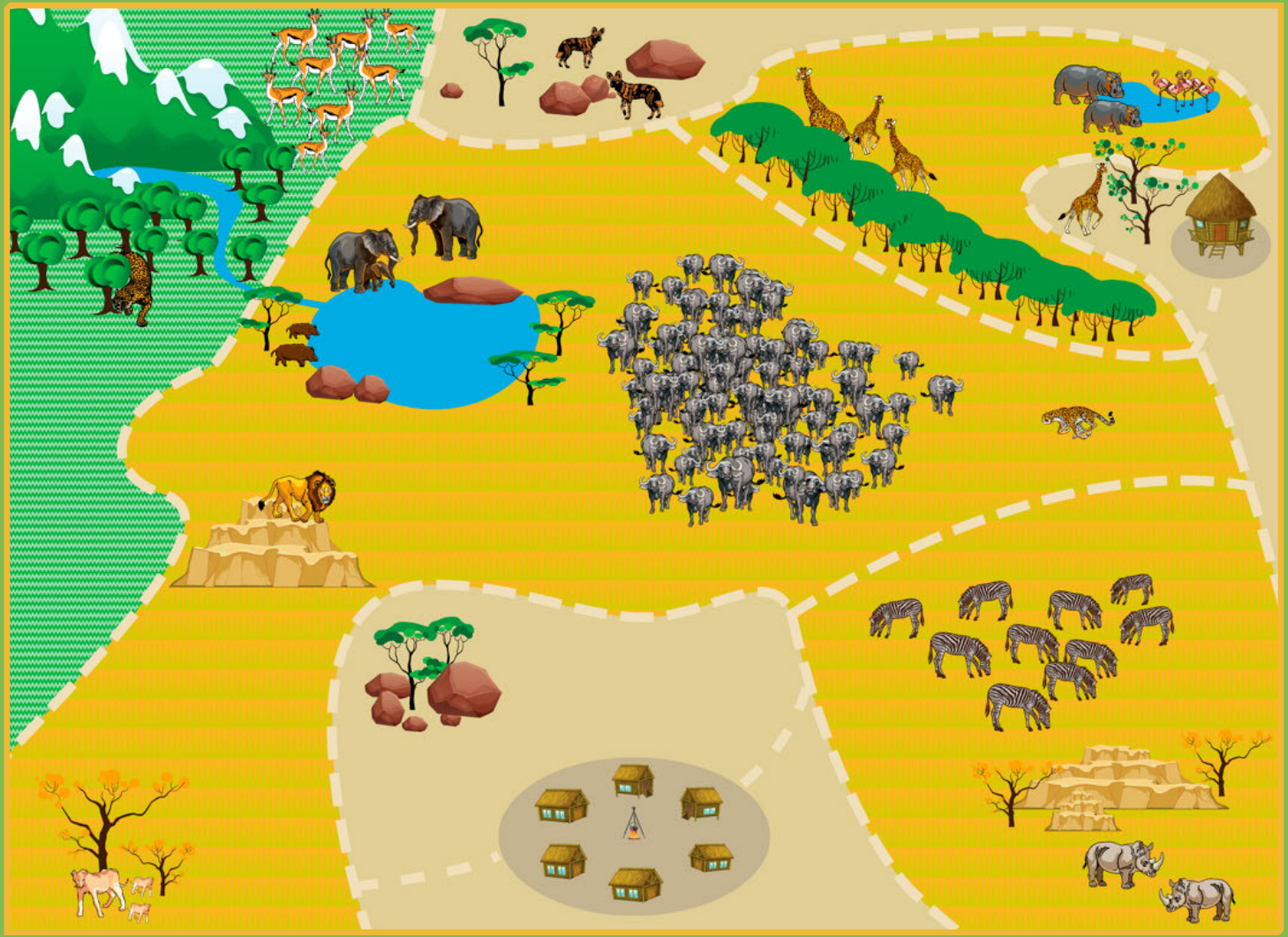

Back

Next

www.planbee.com

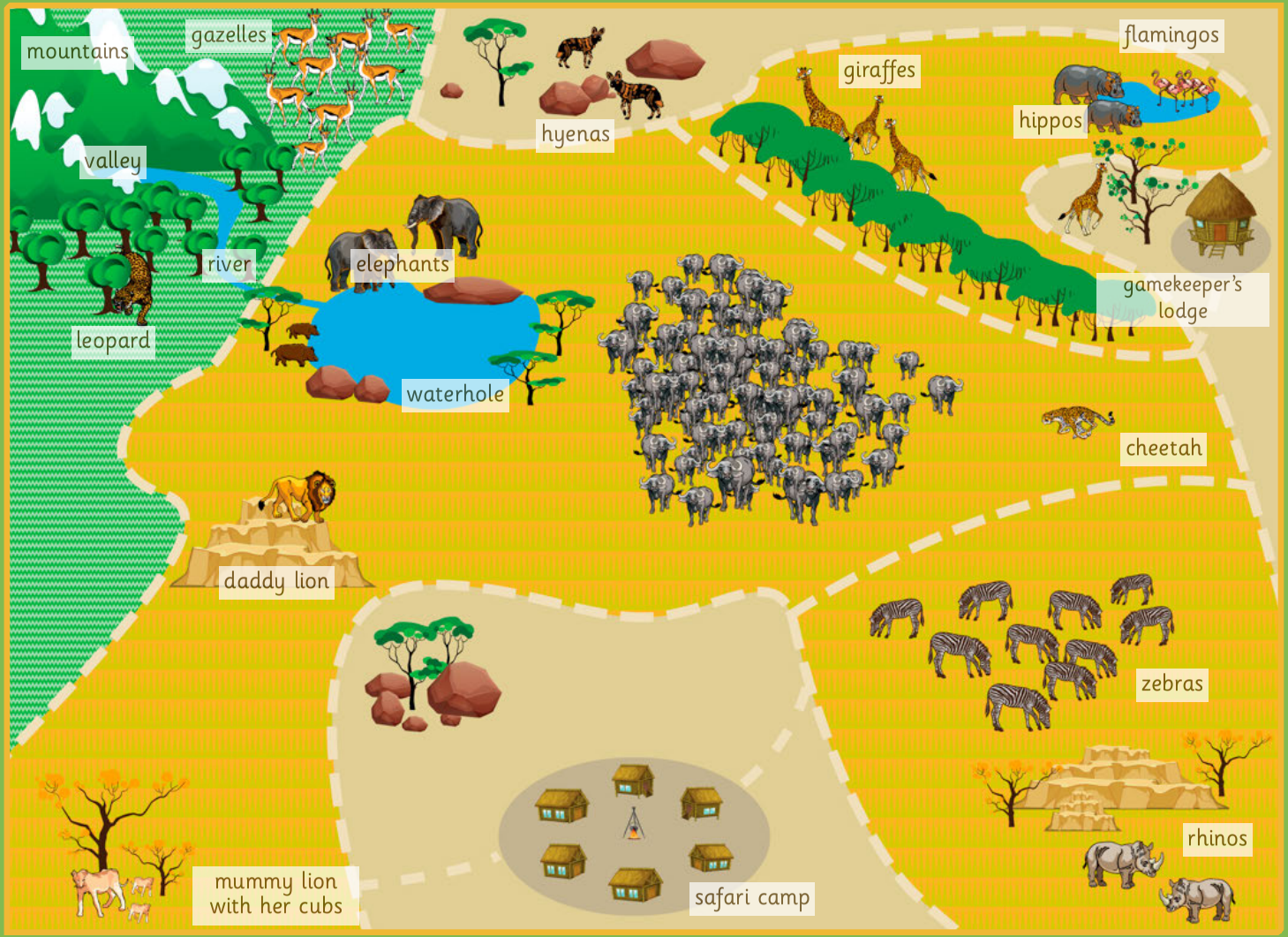

Back

Next

www.planbee.com

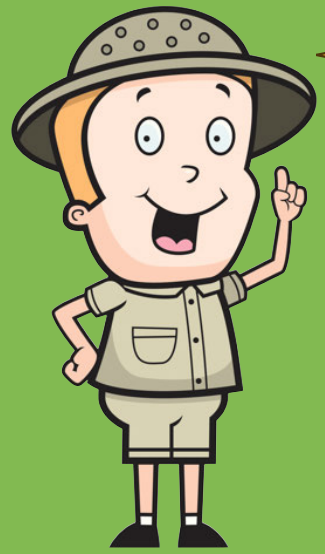

Today we are going to be describing where all these different animals and features are on the map and how to get from one place to another.

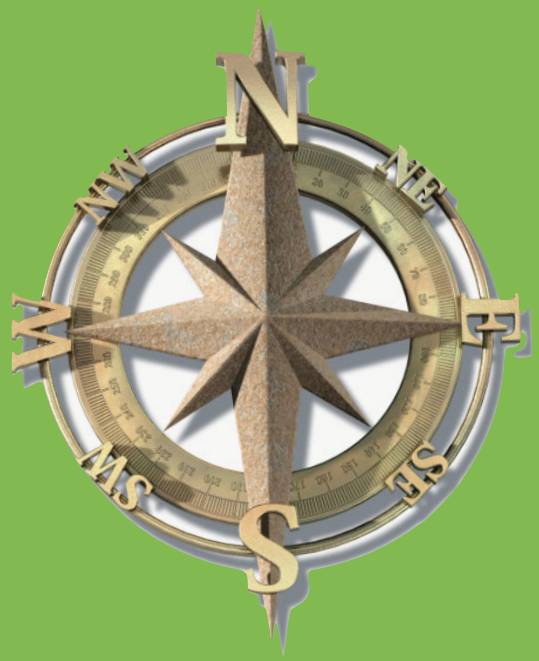

When we are describing where places are on a map, or how to get from one place to another, we can use a **compass** to help us. Compasses have four main points: north, south, east and west.

Back

Next

www.planbee.com

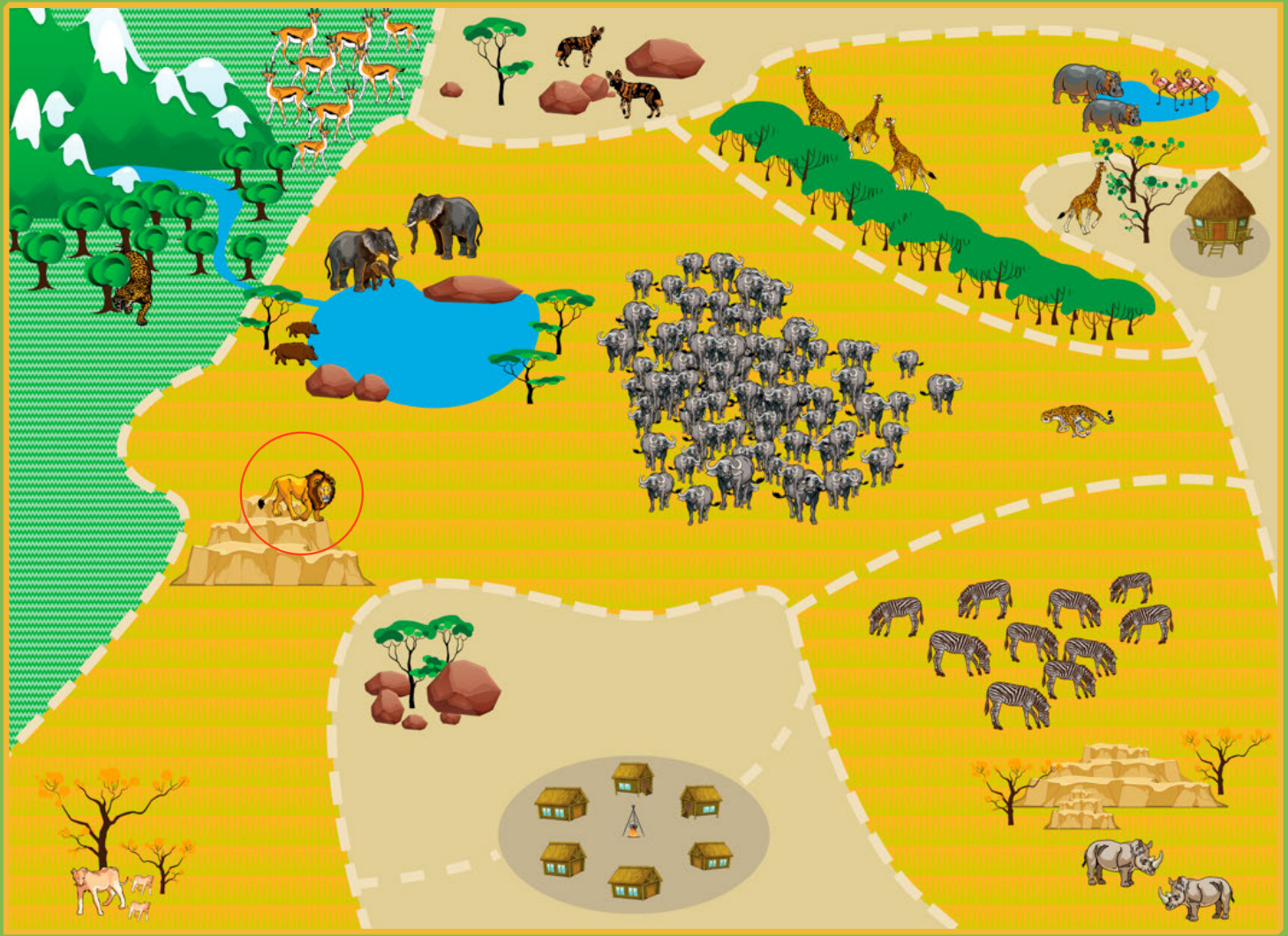

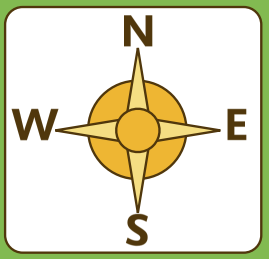

If the daddy lion travelled **east**, which animal would he get to?

Back

www.planbee.com

Next

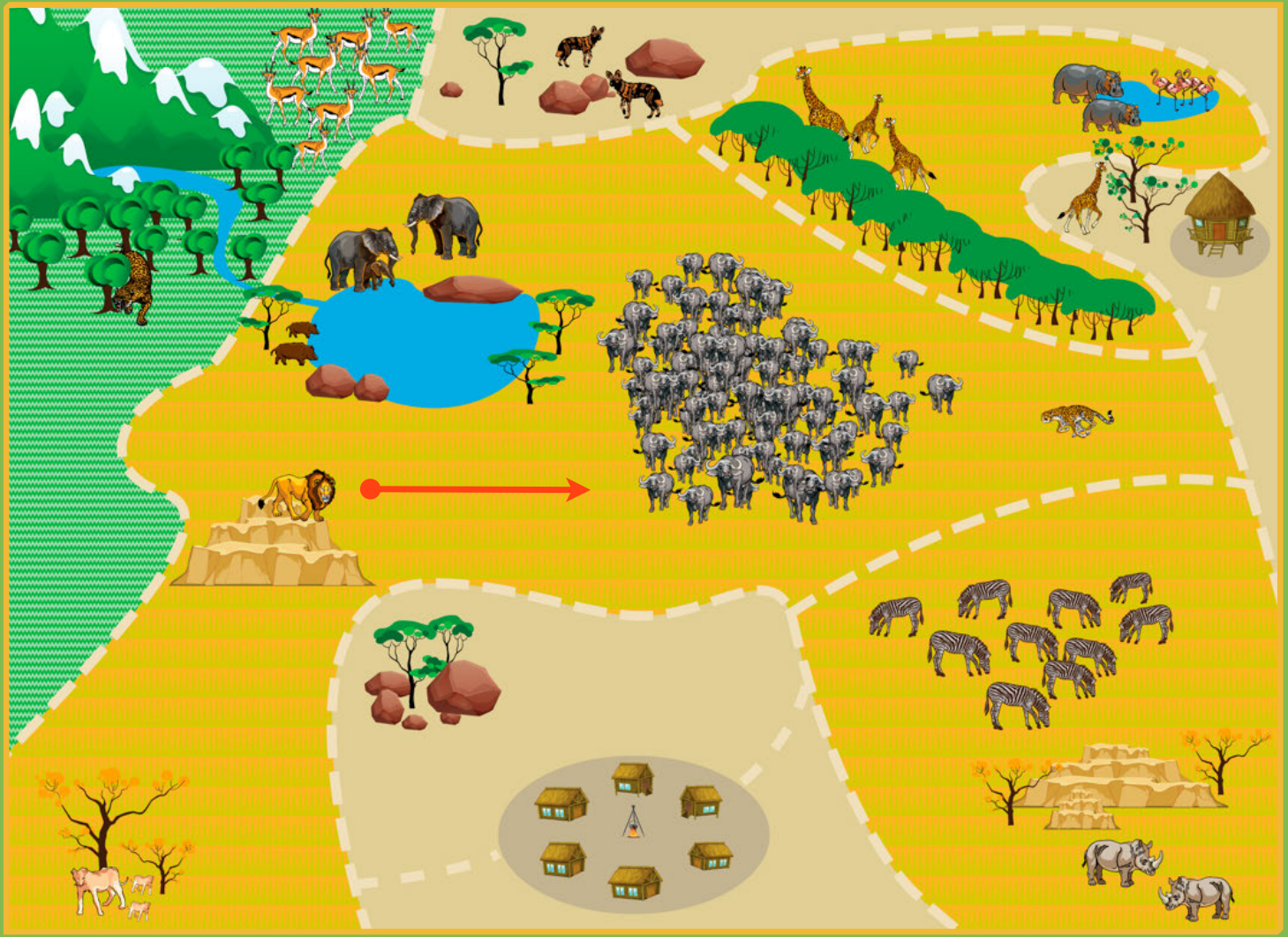

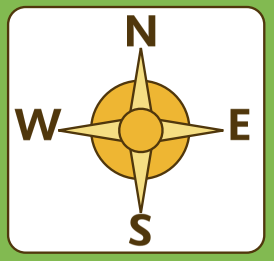

The lion would get to the **buffalo** if he travelled east.

Back

Next

www.planbee.com

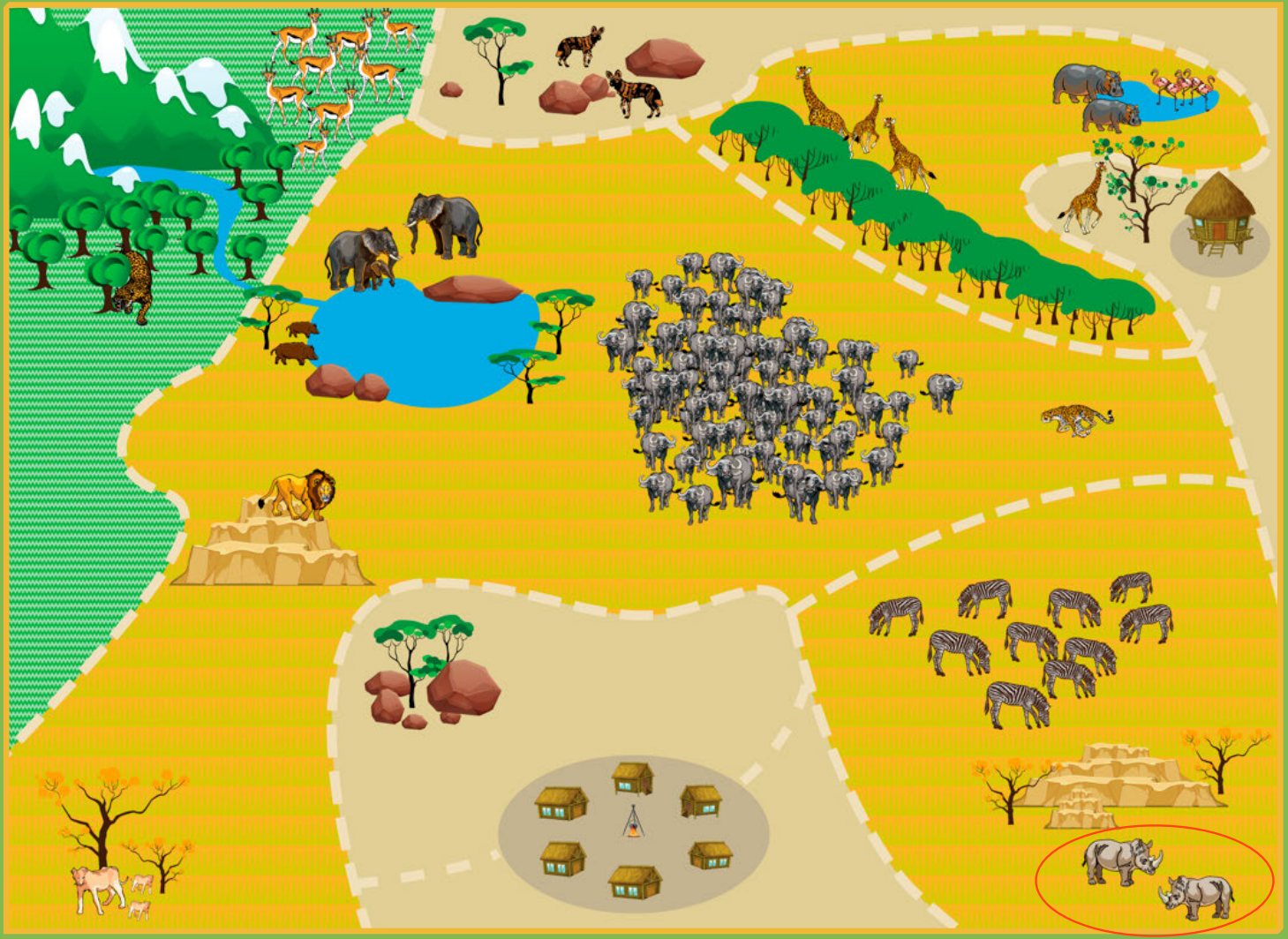

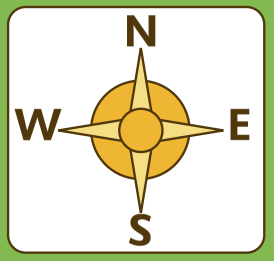

If the rhinos travelled **north**, which animal would they get to?

Back

Next

www.planbee.com

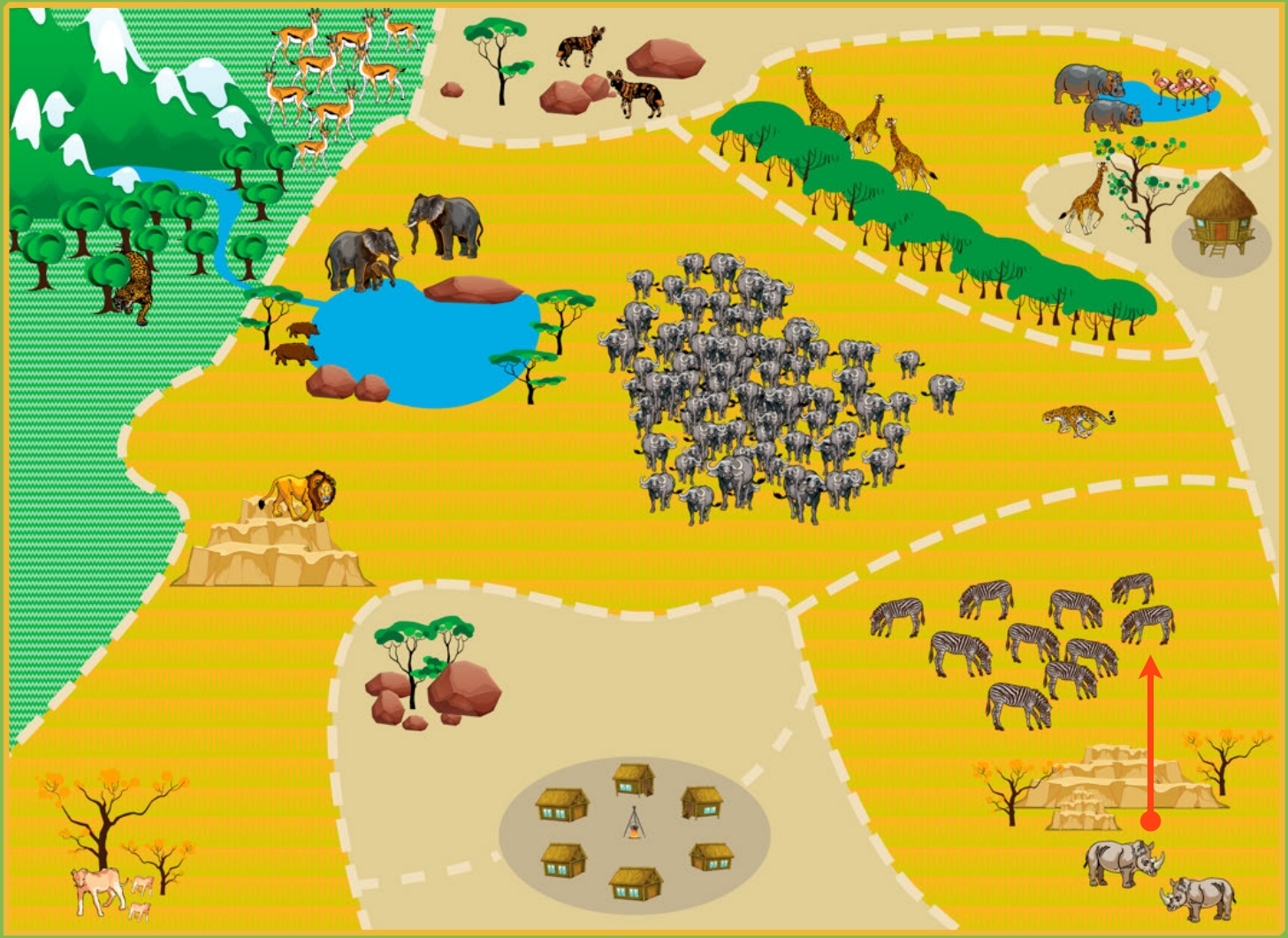

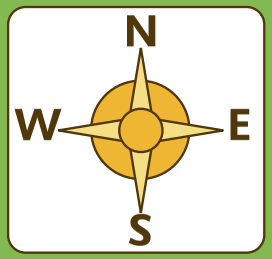

The rhinos would get to the **zebras** if they travelled north.

Back

Next

www.planbee.com

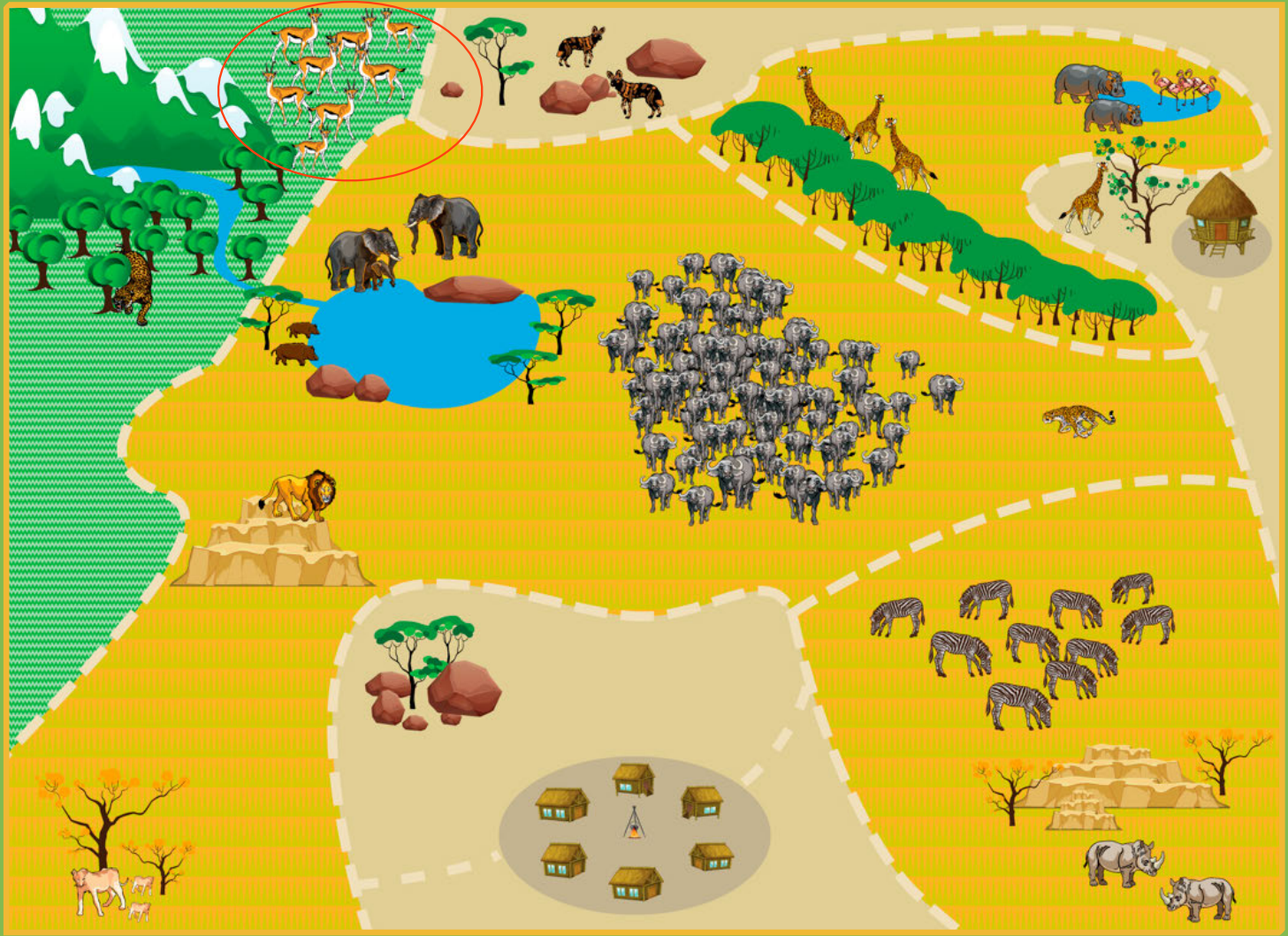

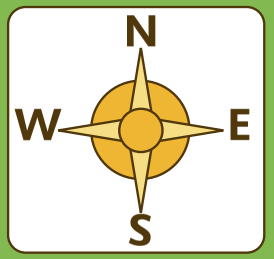

If the gazelles travelled **south**, which animal would they get to?

Back

Next

www.planbee.com

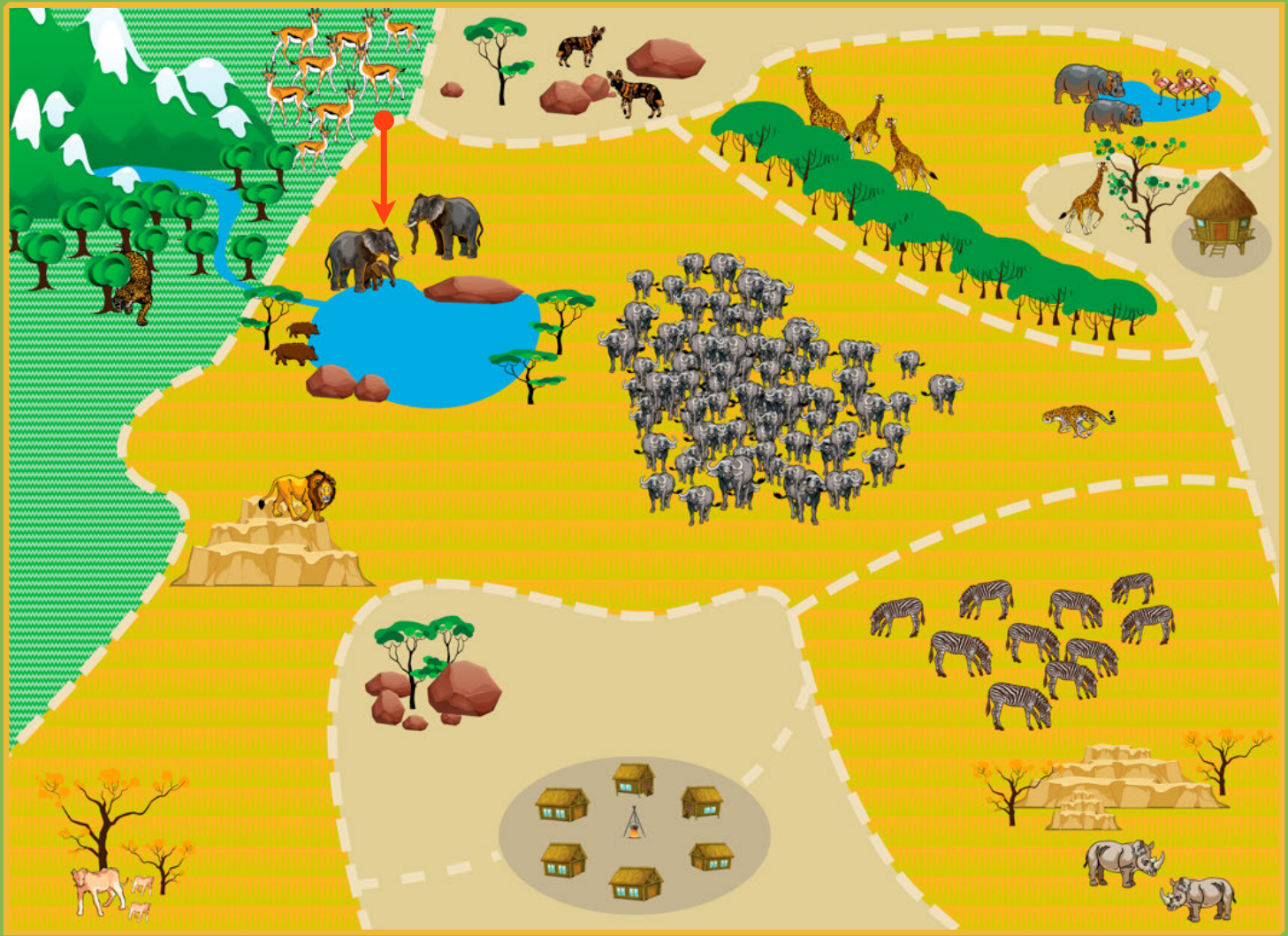

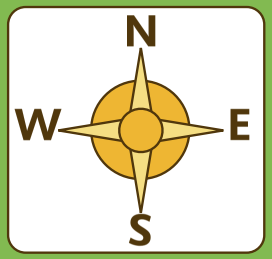

The gazelles would get to the **elephants** if they travelled south.

Back

Next

www.planbee.com

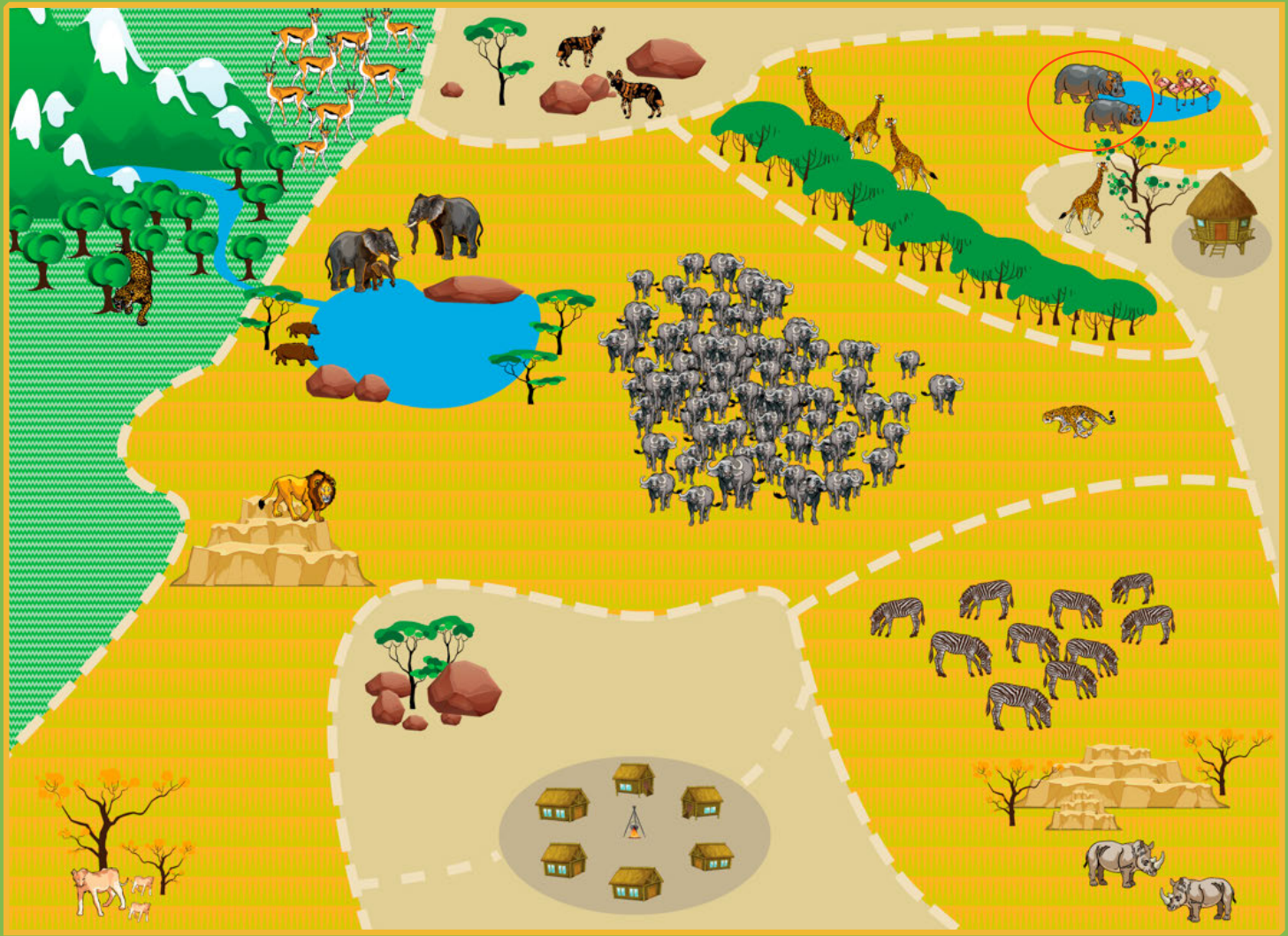

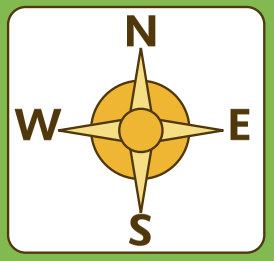

If the hippos travelled **west**, which animal would they get to?

Back

Next

www.planbee.com

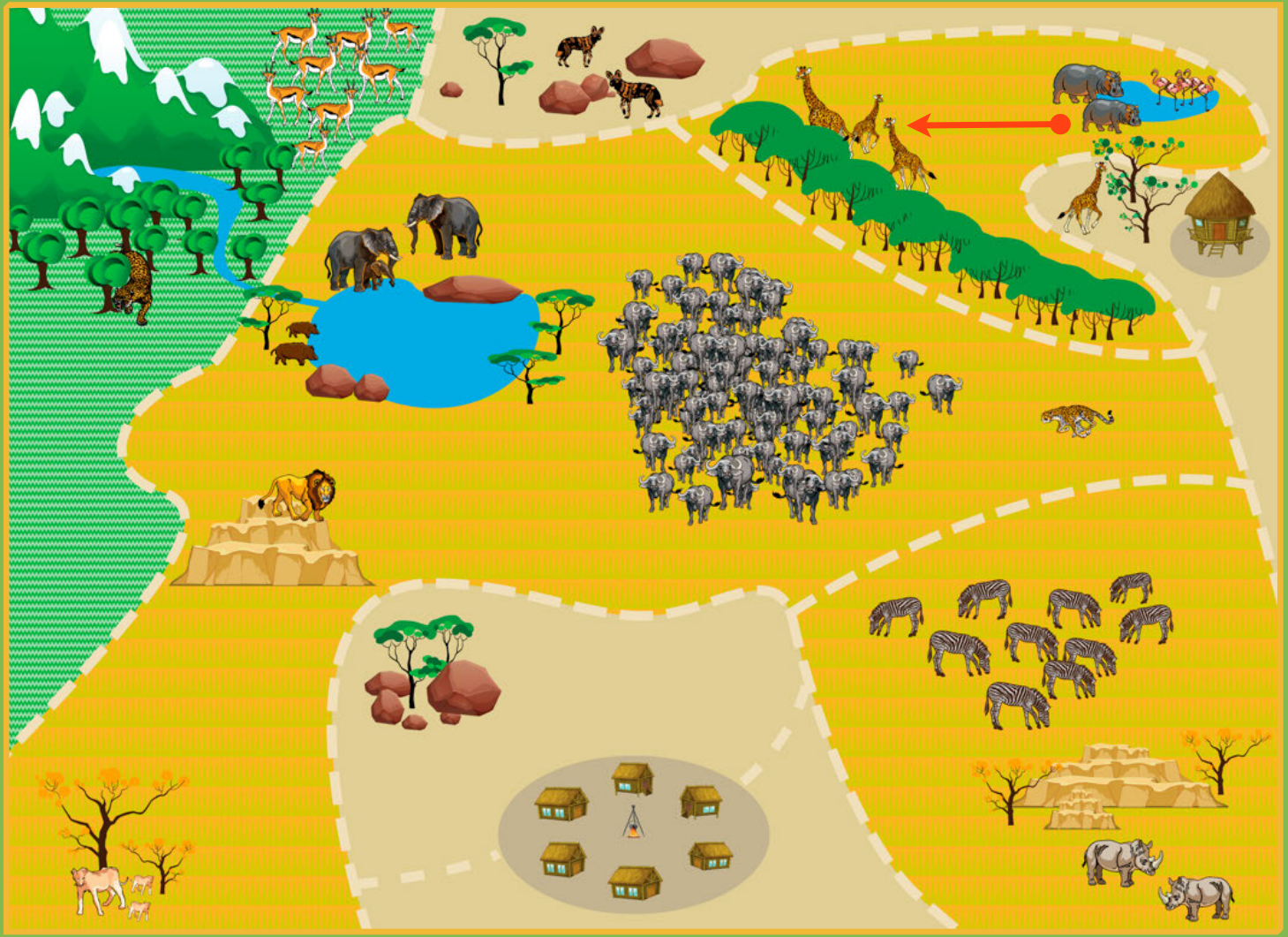

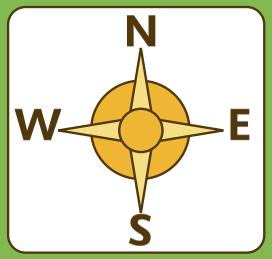

The hippos would get to the **giraffes** if they travelled west.

Back

Next

www.planbee.com

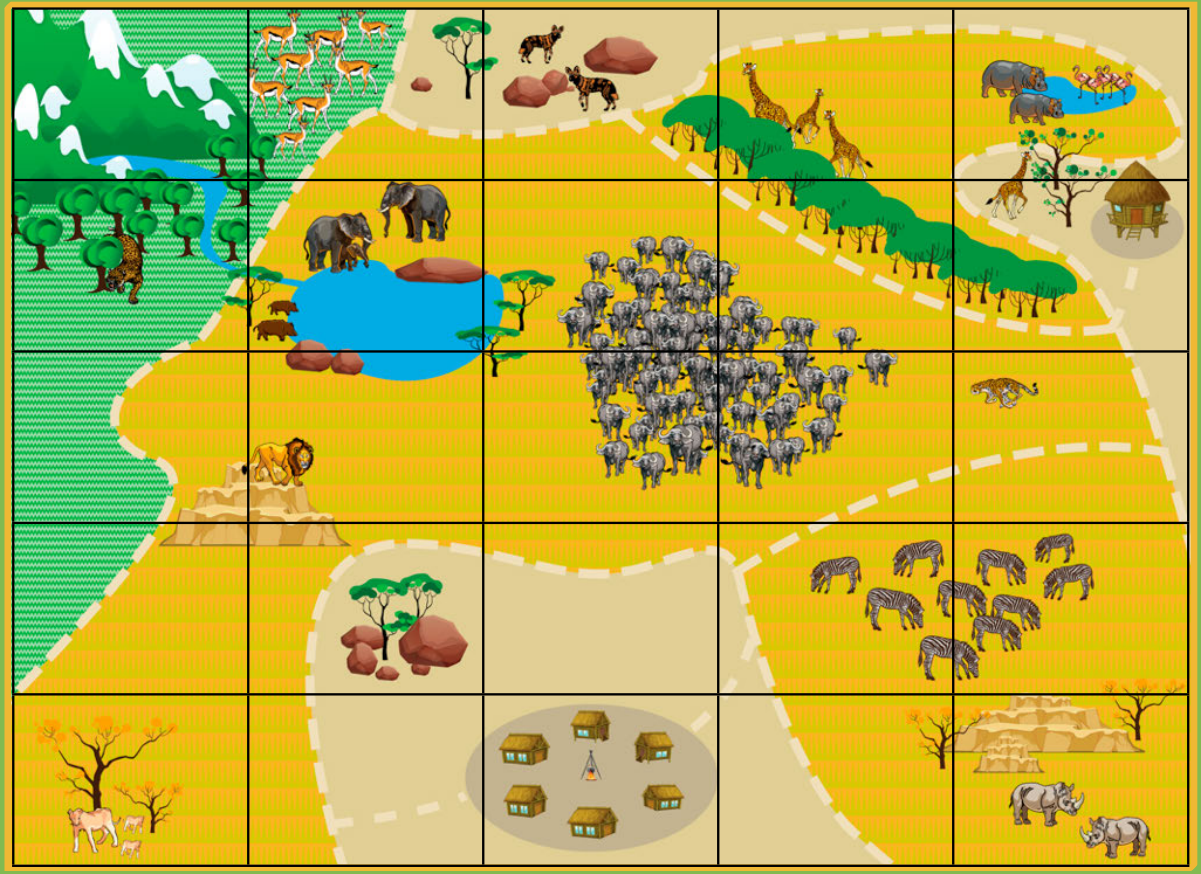

Sometimes maps are split into grids to make them easier to navigate around, like this:

If you start at the square the **mummy lion** is in and travel three squares **north**, what do you get to?

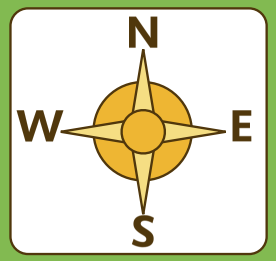

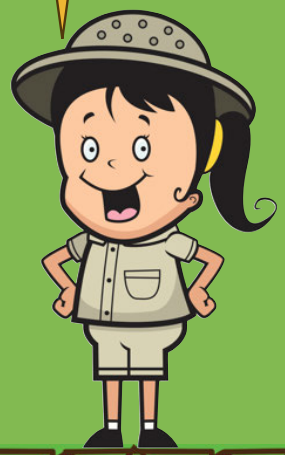

Back

Next

www.planbee.com

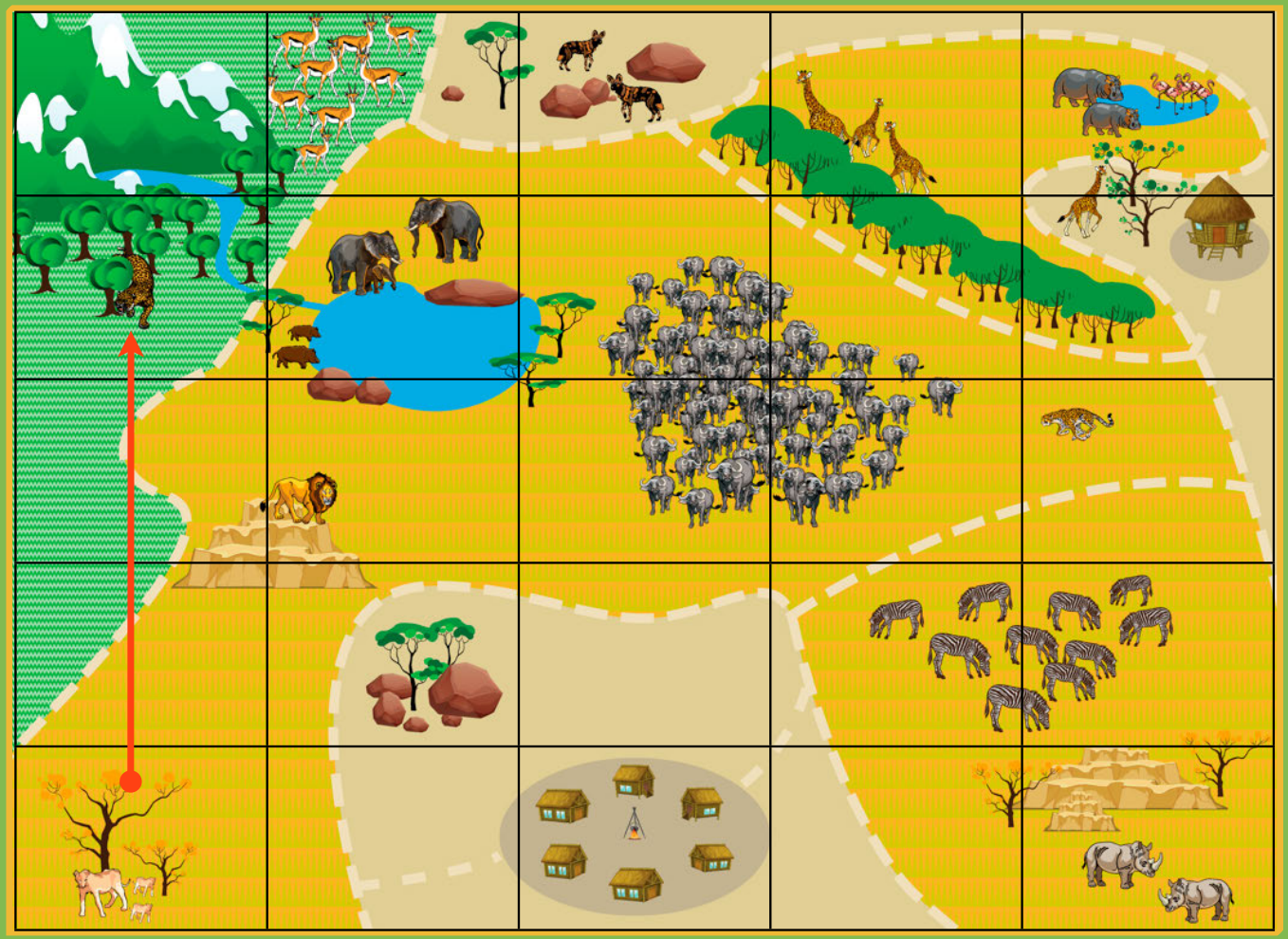

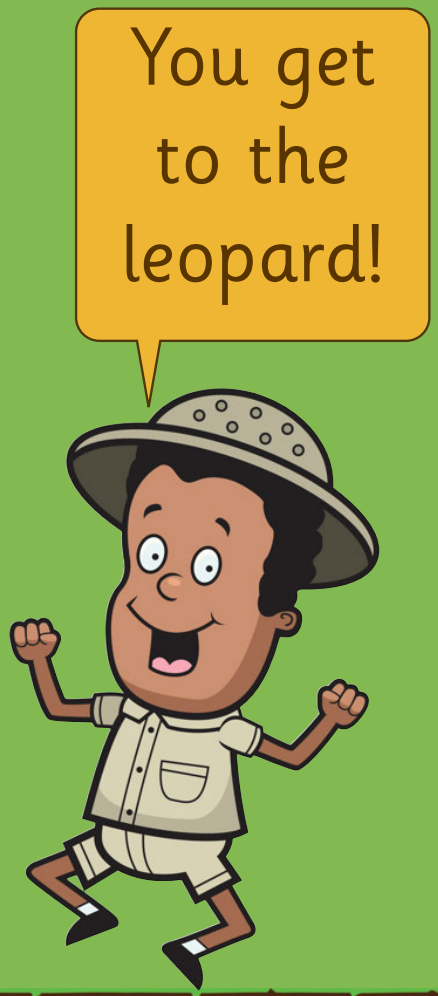

Back

Next

www.planbee.com

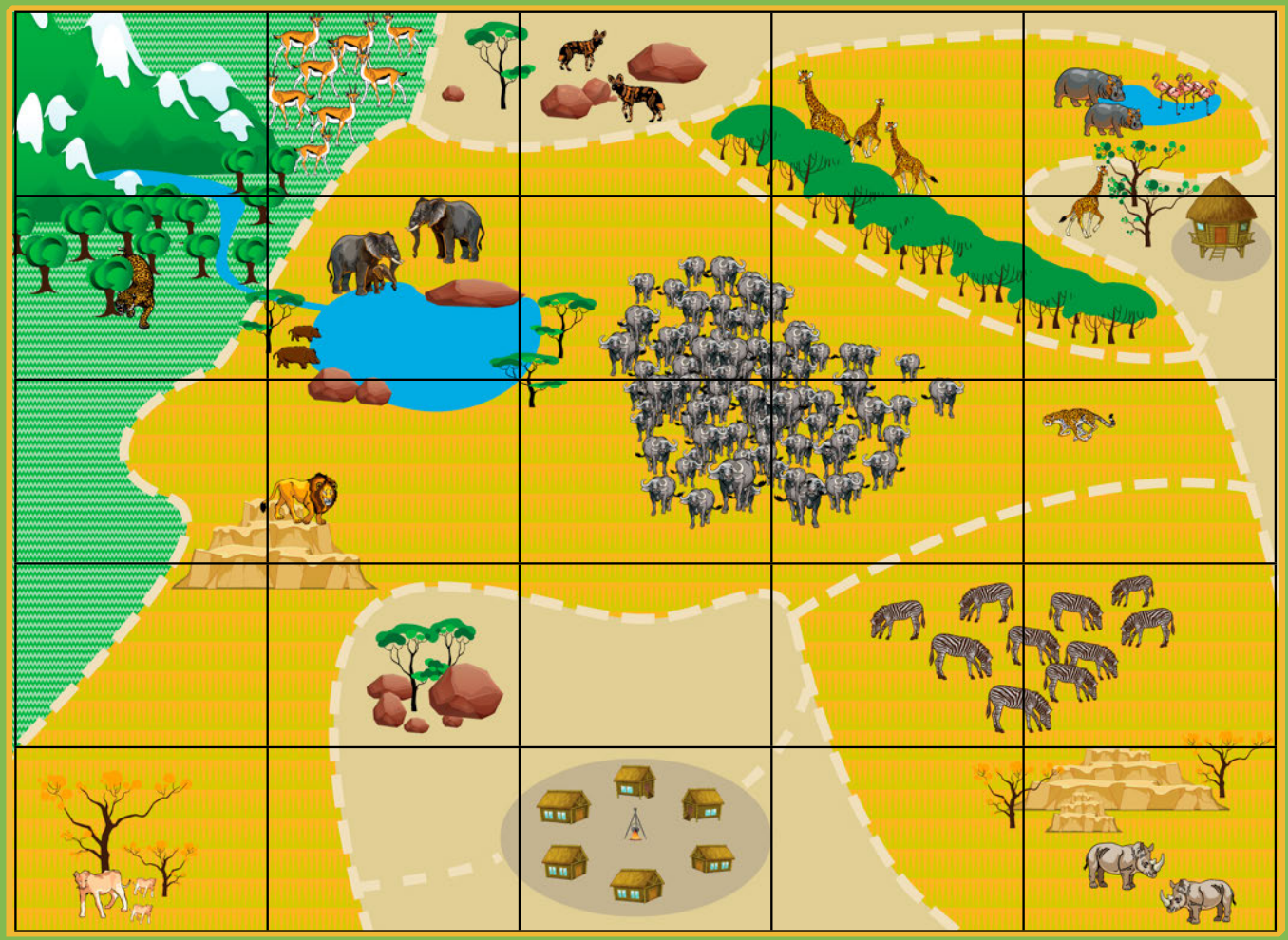

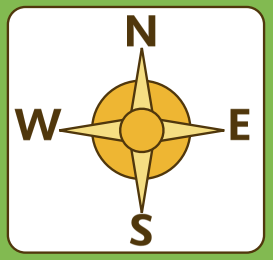

If you started at the square with the **elephants** and travelled one square **north**, what would you get to?

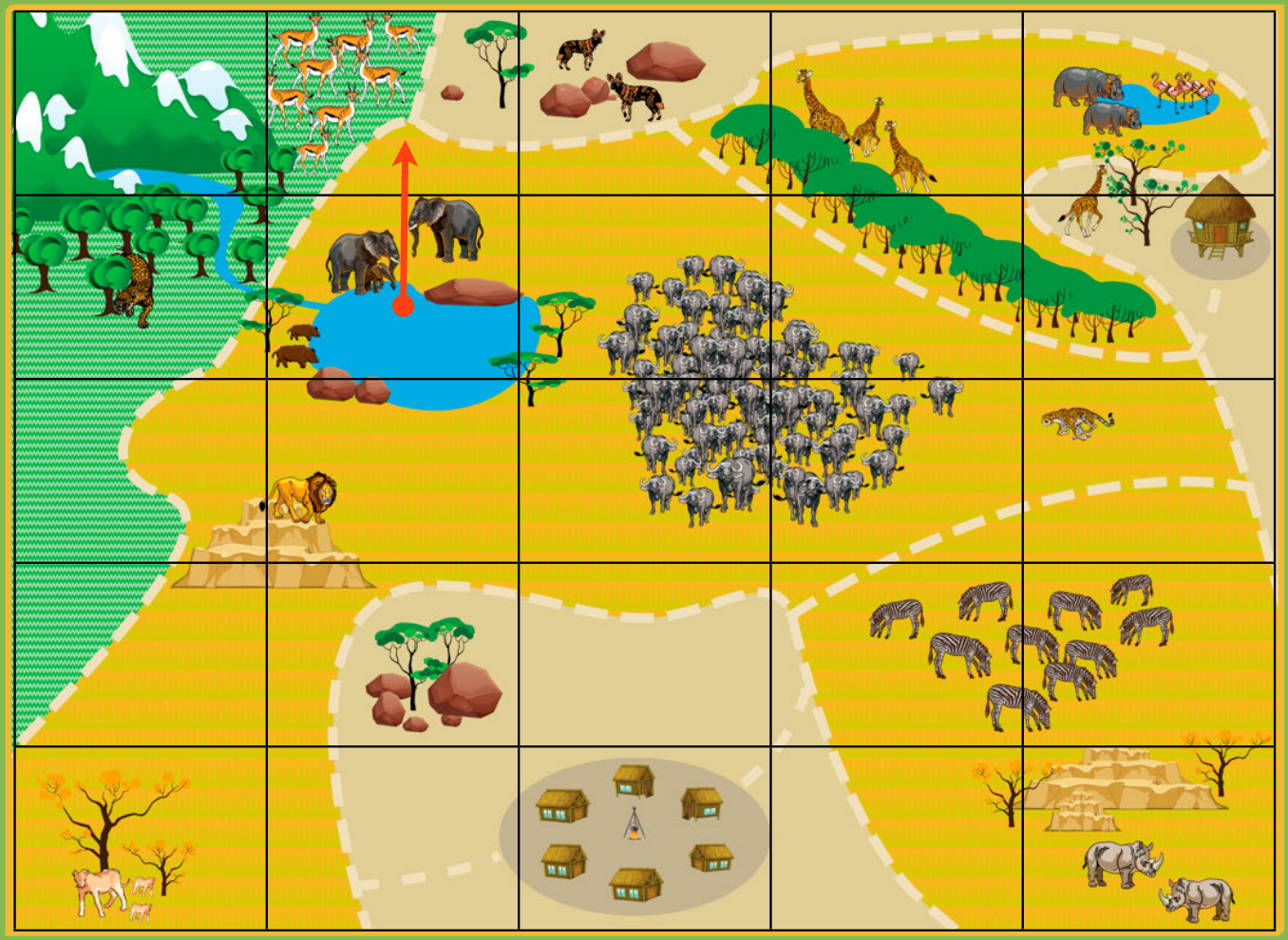

You get to the gazelles!

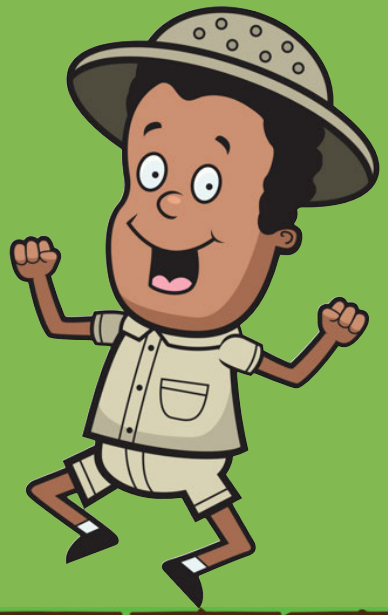

Back

Next

www.planbee.com

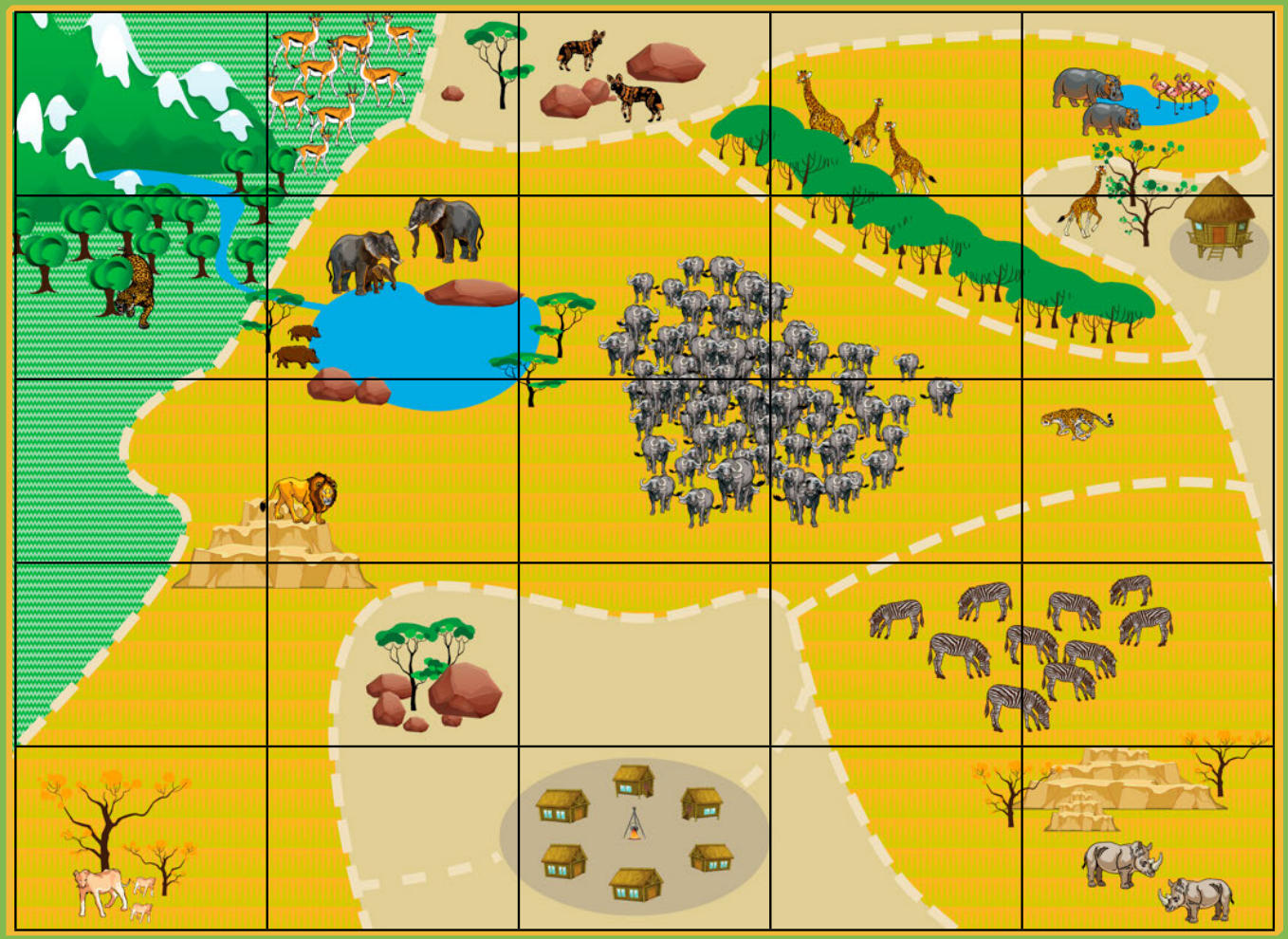

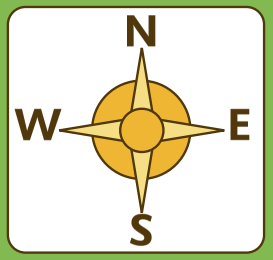

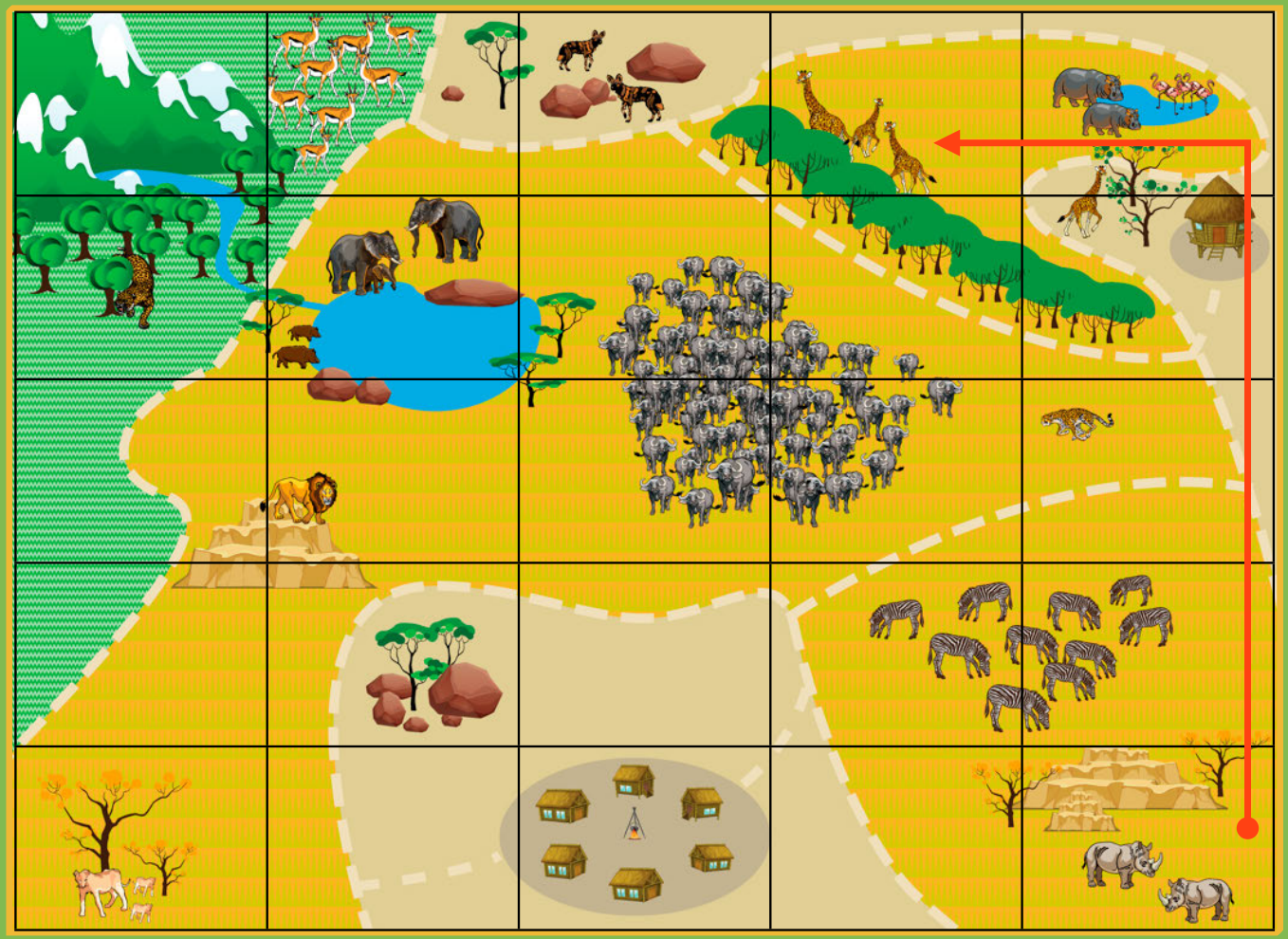

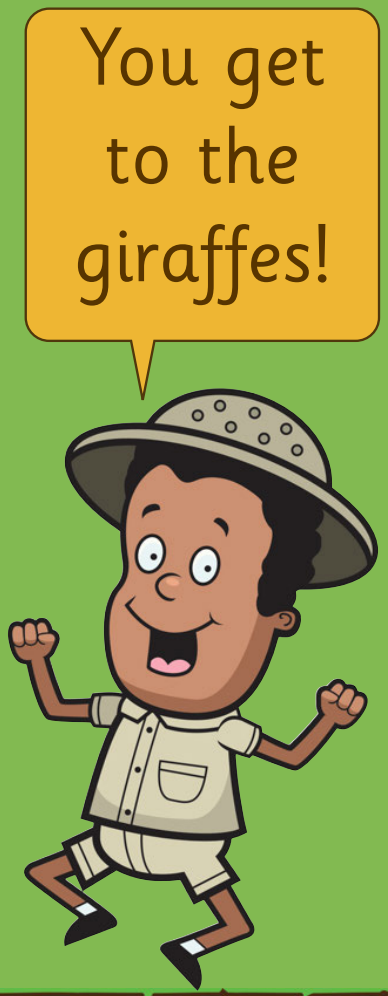

If you started at the square with the **rhinos** and travelled four squares **north** and one square **west**, what would you get to?

Back

www.planbee.com

Next

Back

Next

www.planbee.com

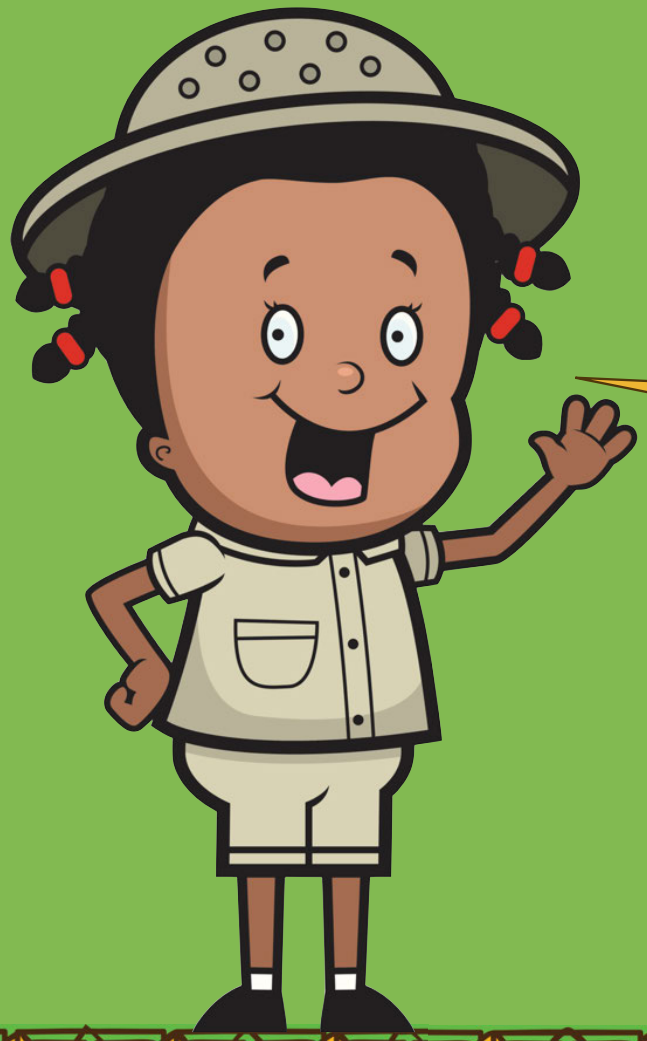

Well done!

Are you ready to try some map work by yourself?

Back

Next

www.planbee.com

Plenary

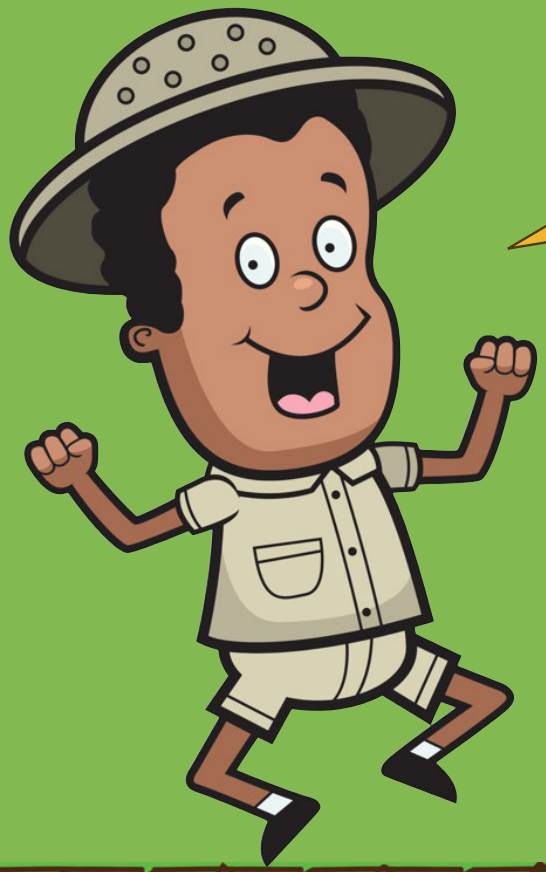

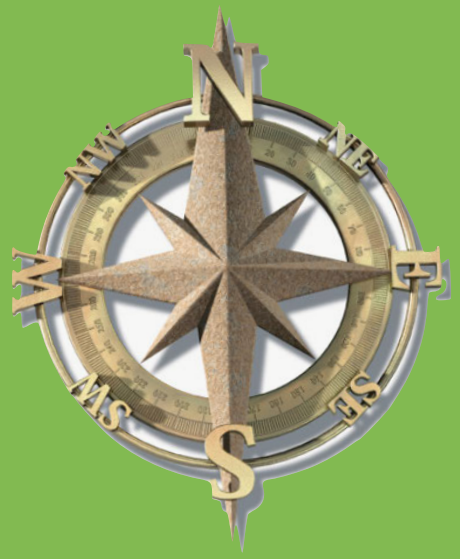

Using a compass, find north and turn to face that direction.
Which way do you need to turn to face south?

Now try it with other points on the compass!

Back

www.planbee.com

Next